Cambridge International AS & A Level

**Cambridge International Examinations**
Cambridge International Advanced Subsidiary and Advanced Level

**GEOGRAPHY** **9696/32**

Paper 3 Advanced Human Options **May/June 2016**

INSERT

**1 hour 30 minutes**

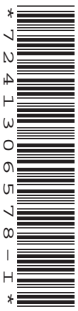

**READ THESE INSTRUCTIONS FIRST**

This Insert contains all the Figures referred to in the questions.

This document consists of **5** printed pages and **3** blank pages.

DC (NH/SW) 113782/3
© UCLES 2016

CAMBRIDGE International Examinations

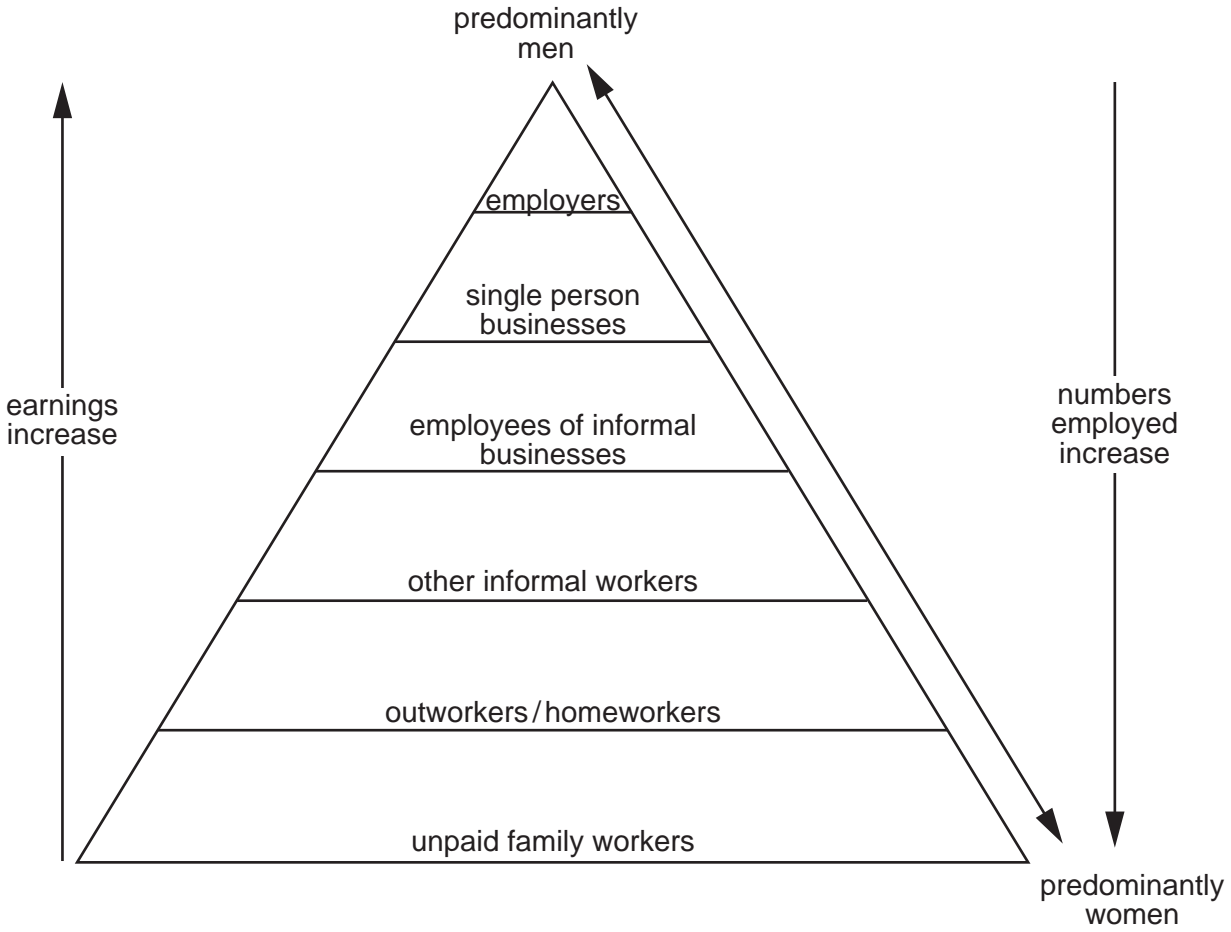

**Fig. 1 for Question 2**

**Some characteristics of employment in the informal sector of manufacturing and services**

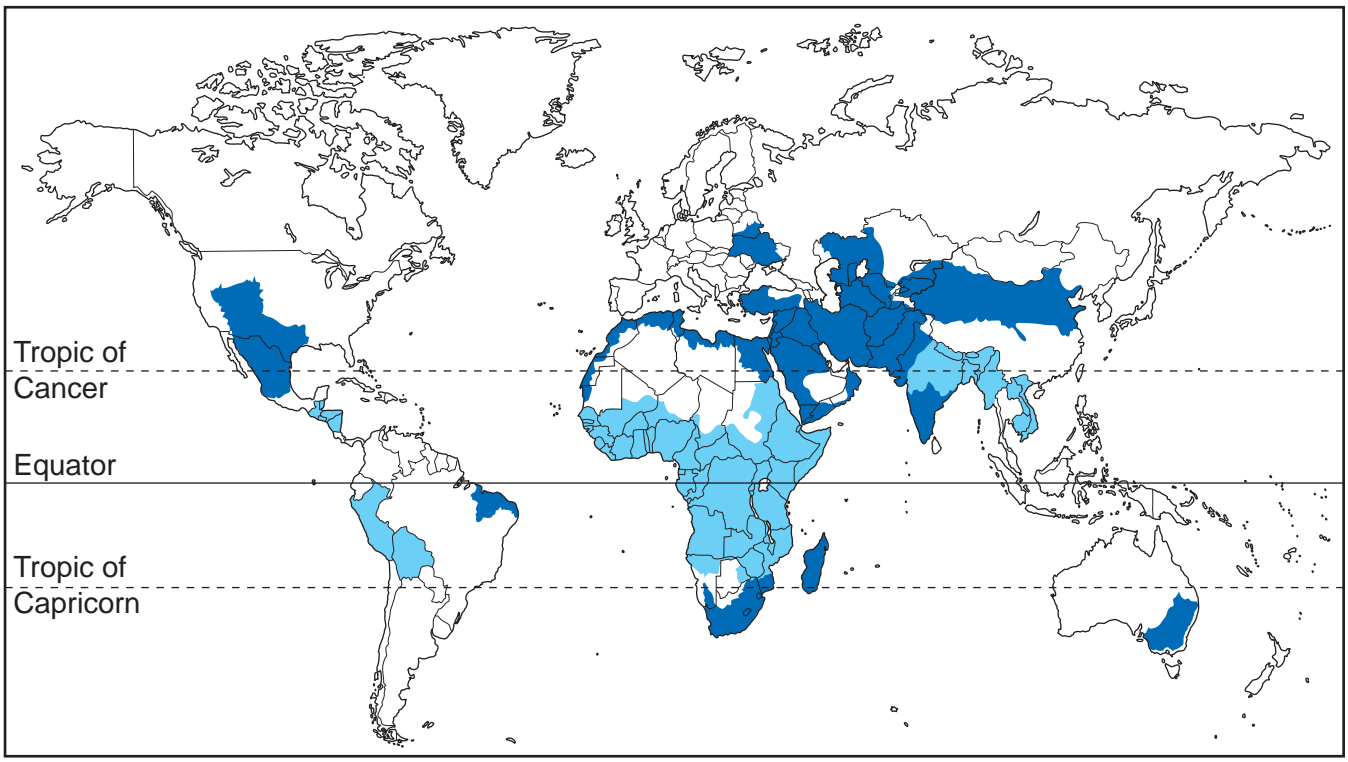

**Fig. 2 for Question 4**

**Projected water scarcity in 2025**

**Key**

economic water scarcity

physical water scarcity

Economic water scarcity is where lack of development limits people's access to water even though water is available.

Physical water scarcity is where the use of water by people is approaching or exceeding the sustainable limit.

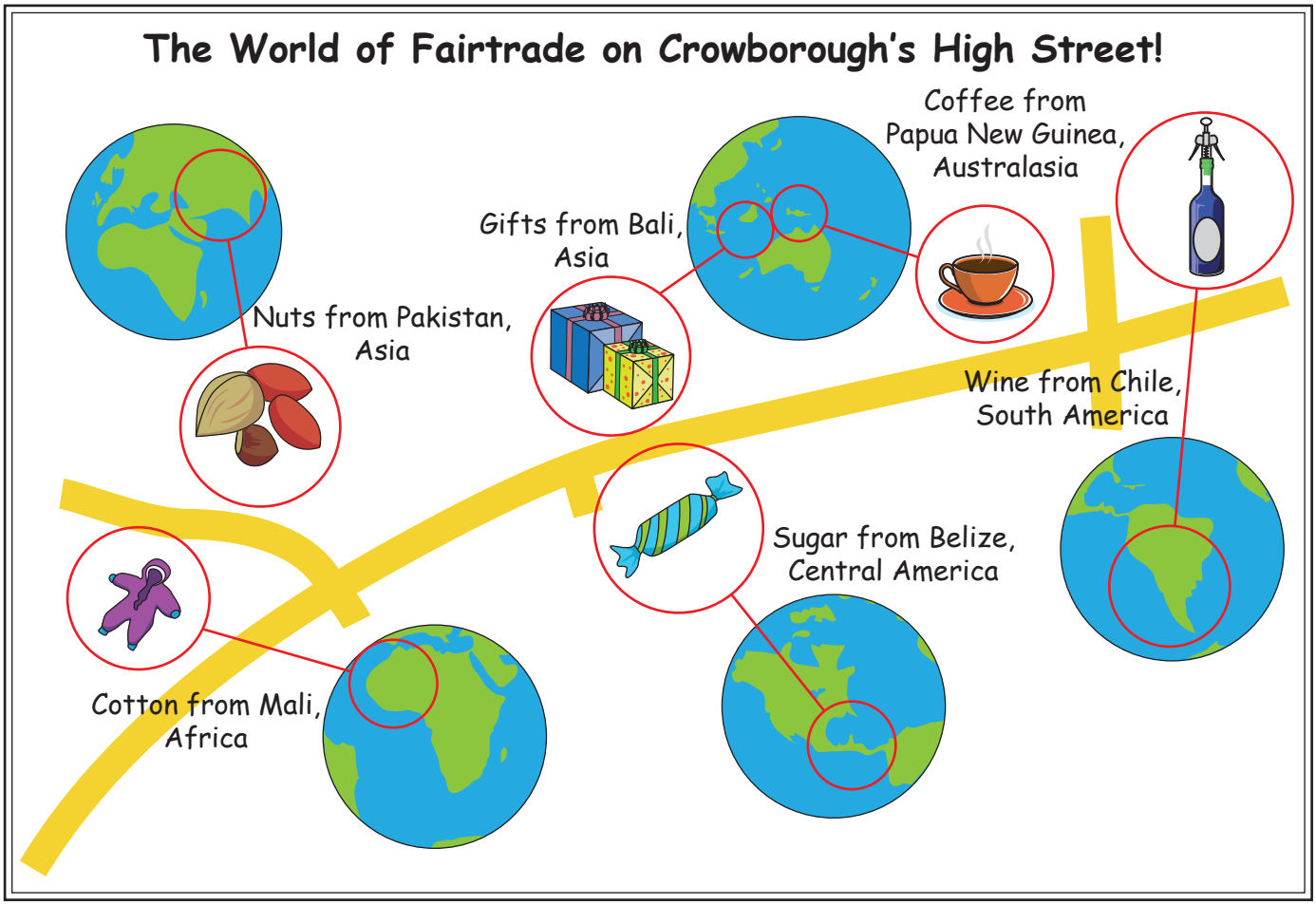

**Fig. 3 for Question 5**

**Poster promoting Fair Trade products in a small town in an MEDC**

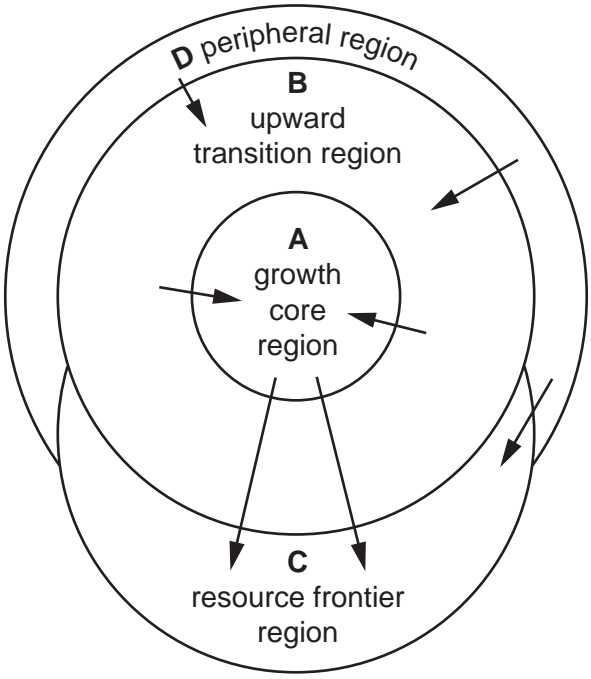

**Fig. 4 for Question 8**

**The core-periphery model of regional development**

**Key**

→ flows of labour, capital, goods and raw materials

**BLANK PAGE**

© UCLES 2016

**BLANK PAGE**

© UCLES 2016

**BLANK PAGE**

Permission to reproduce items where third-party owned material protected by copyright is included has been sought and cleared where possible. Every reasonable effort has been made by the publisher (UCLES) to trace copyright holders, but if any items requiring clearance have unwittingly been included, the publisher will be pleased to make amends at the earliest possible opportunity.

To avoid the issue of disclosure of answer-related information to candidates, all copyright acknowledgements are reproduced online in the Cambridge International Examinations Copyright Acknowledgements Booklet. This is produced for each series of examinations and is freely available to download at www.cie.org.uk after the live examination series.

Cambridge International Examinations is part of the Cambridge Assessment Group. Cambridge Assessment is the brand name of University of Cambridge Local Examinations Syndicate (UCLES), which is itself a department of the University of Cambridge.

© UCLES 2016